Quiz 8-1

Name_____ Date_____ 24pt.

WORD BOX

trapezoid	square	triangle
rectangle	circle	hexagon

		Name of shape	Number of sides	Number of vertices	Number of angle
1.	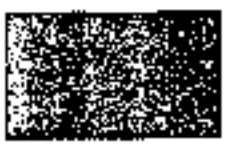				
2.	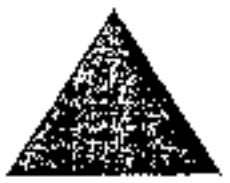				
3.	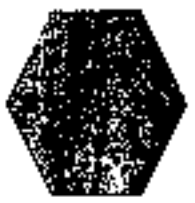				
4.	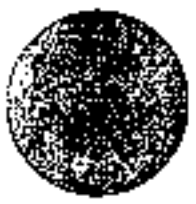				
5.	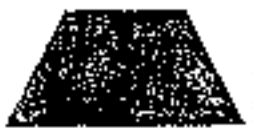				
6.	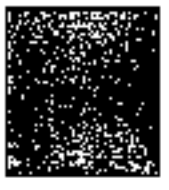				